Name _____ Date _____

Algebraic Word Problems with Perimeter #1 Ms. Tran

1.

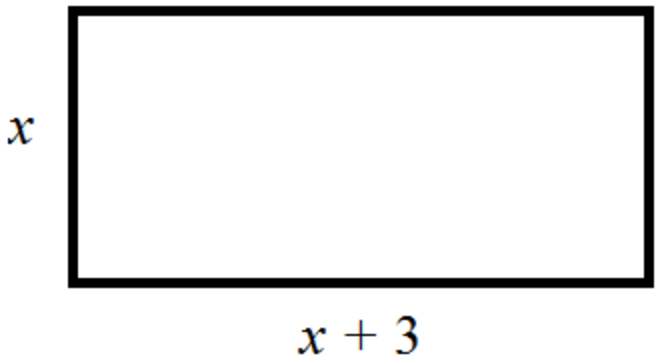

The perimeter of the rectangle is 34 meters. Find the width and length for the rectangle.

2.

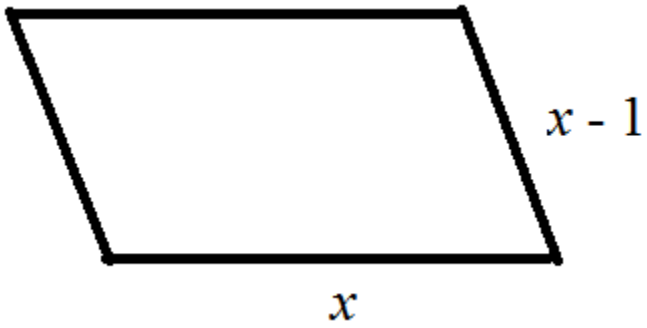

The perimeter of the parallelogram is 22 centimeters. Find the width and length for the parallelogram.

3.

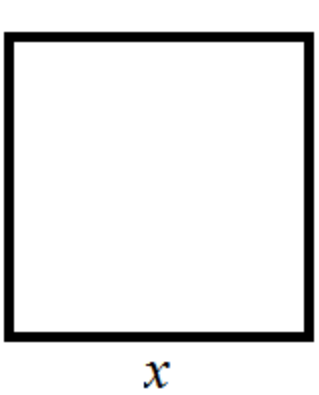

The perimeter of the square is 36 inches.
What is the measure of one side of the square?

4.

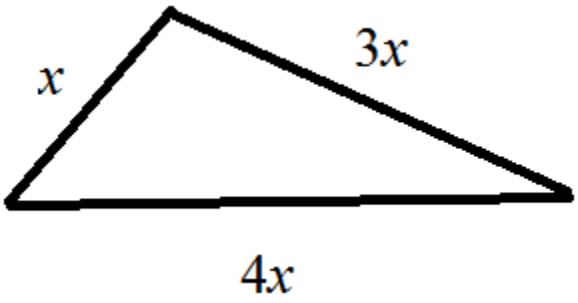

The perimeter of the triangle is 72 meters. What is the measure of the largest side of the triangle?